Prénom : _____ Date : _____

Les nombres de 0 à 10

1.

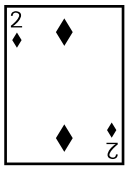

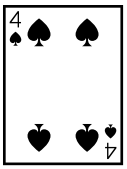

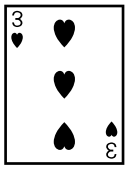

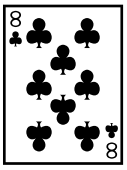

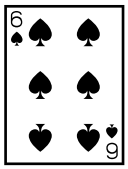

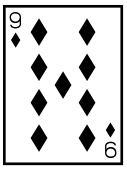

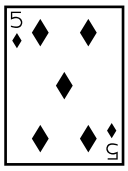

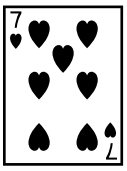

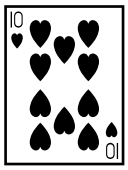

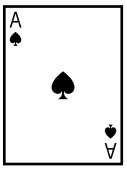

Ecris le nombre.

http://lescoccinelles.free.fr

2.

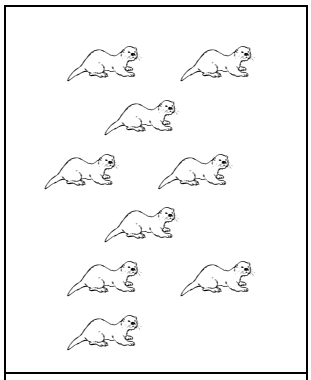

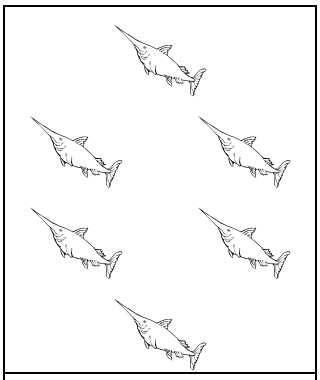

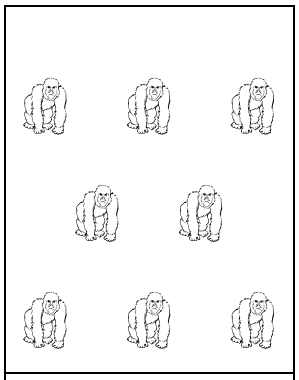

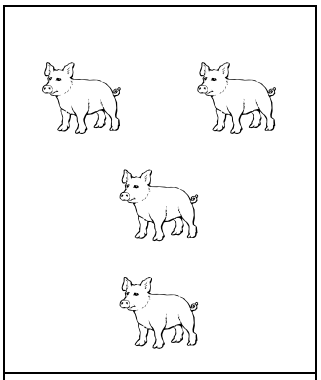

Dénombre les collections.

3.

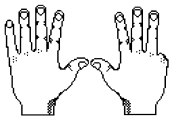

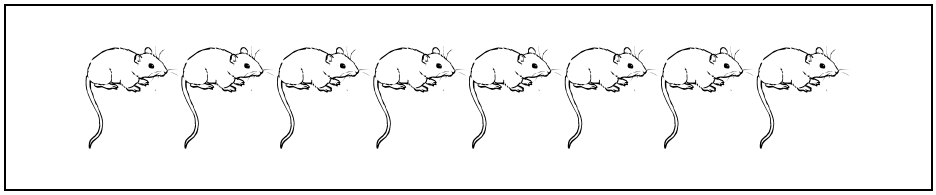

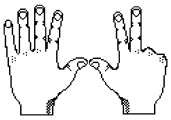

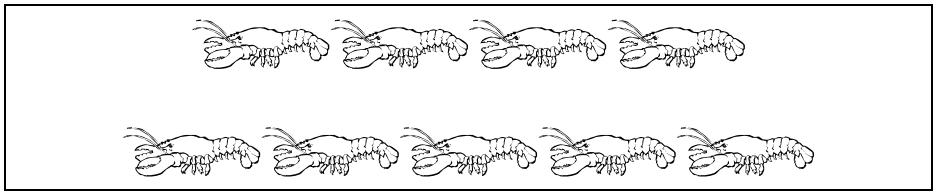

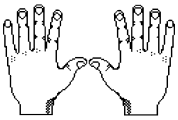

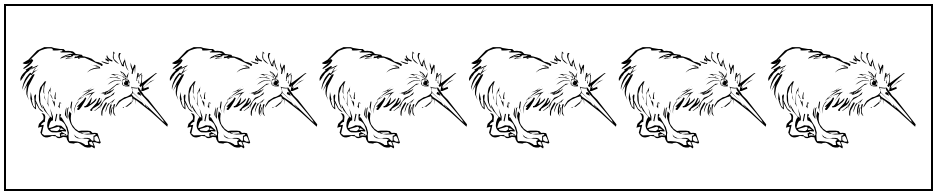

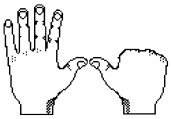

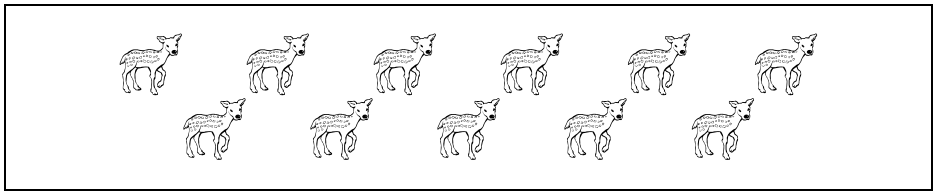

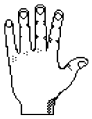

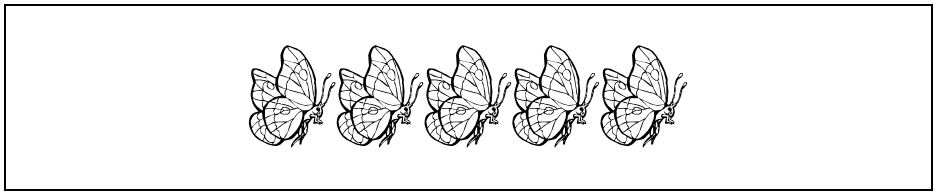

Associe chaque dé à une collection.